Fiche méthode : les schémas des objets utilisés cette année

Q1. Recopier dans le tableau les schémas et les apprendre par cœur.

B ……	Tube à e……	E ……. graduée	P……. graduée
Sp ……	V…….. de m……	Bal……..	

Q2. A la maison pour s'entrainer, cacher la colonne réponse et faire ce qui est demandé.

Ecrire le nom correspondant au schéma	Réponses
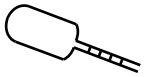	Pipette graduée
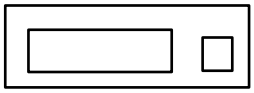	balance
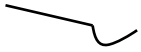	spatule
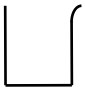	bécher
	Verre de montre
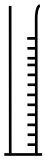	Eprouvette graduée
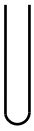	Tube à essai

Réaliser le schéma correspondant au nom	Réponses
Verre de montre	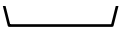
Spatule	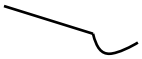
Bécher	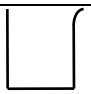
Tube à essai	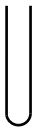
balance	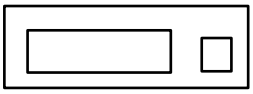
Eprouvette graduée	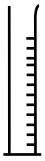
pipette graduée	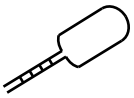